Class: 8th | **Summative Assessment 1** | Marks: 30

Subject: English | (Level 2: Based on Kalika Chetarike) | Time: 1.30 Hrs

Q.I Match the following instructions with the suitable picture. **4x1=4**

Instructions	Pictures	Answers
1. Open your book.	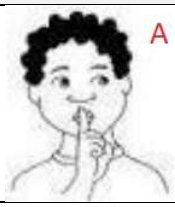	
2. Sit down.	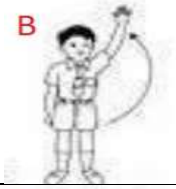	
3. Touch your nose.	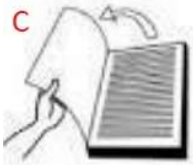	
4. Raise your left hand.	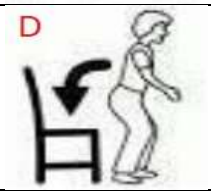	

Q.II

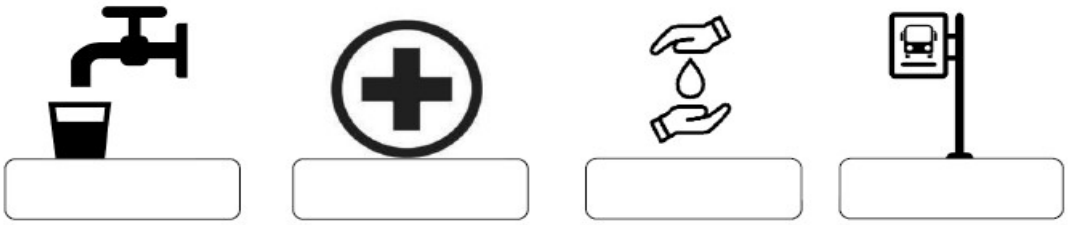

Choose the correct description from the box and write it in the space provided. **4x1=4**

Save water, Drinking water, Bust stop, Hospital

Q. III Words are given in the box. Classify them into two categories. **4x1=4**

Black board, fridge, bedroom, chalk piece, Duster, attendance register, Air cooler, carpet

School	House

Q.IV

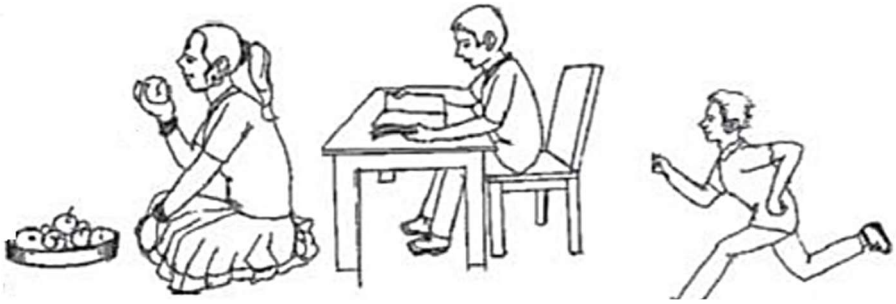

Study the following picture and answer the questions that follow. **3x1=3**

Downloaded from scoringtarget.com

1. What the girl is doing in this picture?
   Answer: _____.
2. The boy is sitting on the table to _____.
   a) sleep b) read c) eat d) write
3. In the third picture the boy is _____.
   a) walking b) jumping c) running d) sitting

Q.V

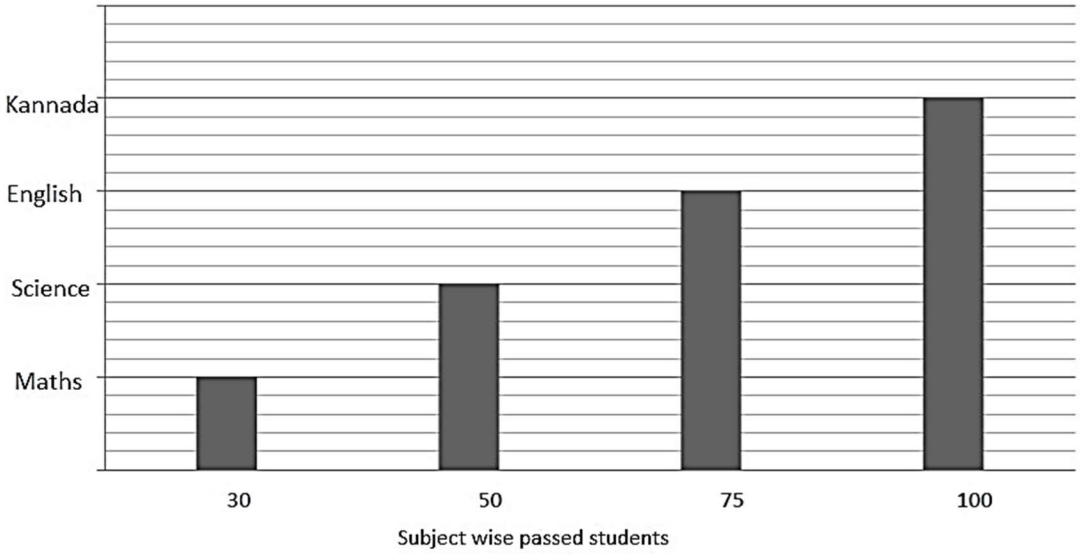

Study the following graph and answer the questions that follow. **4x1=4**

1. How many students were passed in English?
Answer: _____.
2. In which subject did less students pass?
Answer: _____.
3. Which is the highest subject that passed students?
Answer: _____.
4. How many students were passed in Science subject?
Answer: _____.

Q.VI Read the following words and rearrange in the order you see in the dictionary. **3x1=3**

1. come, count, carrot, cement **Answer:**_____.
2. bulk, burger, burglar, but **Answer:**_____.
3. walking, wallet, water, wall **Answer:**_____.

Q.VII Personal letter writing. **1x5=5**

Imagine that you are Suraj/Sujata, studying in 9th standard, Veer Savarkar school, Kalaburagi.

Write a letter to your father informing about your preparation for exam.

Q.VIII Write a message to your mother on Mother's Day. **1x3=3**

Downloaded from scoringtarget.com